KS1 SATs
Information for Parents
DKH Primary School

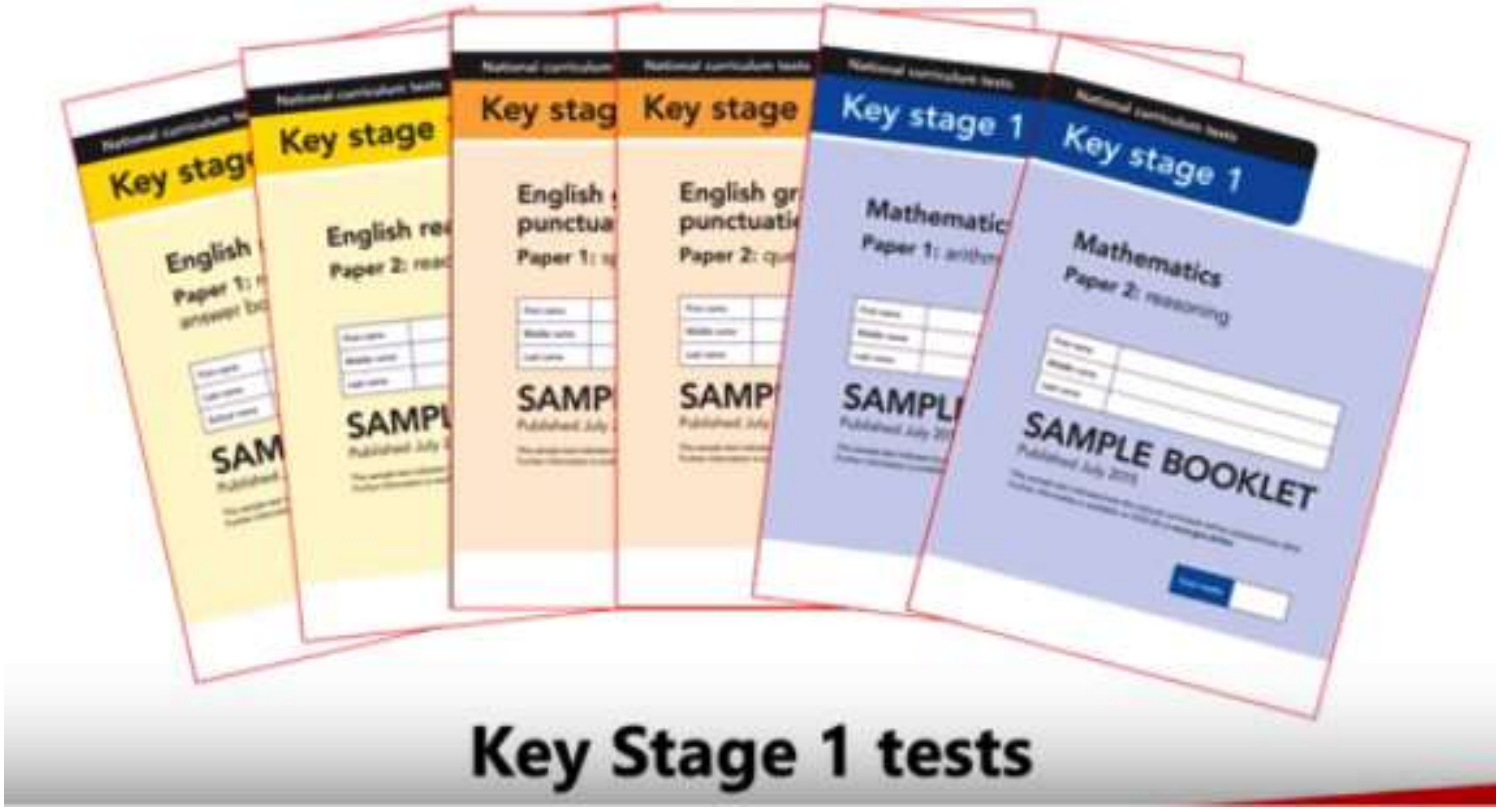

When are the tests?

- KS1 tests must take place in May.

- Each school can choose their own assessment timetable. We carefully spread the tests out across 3 weeks.

- When we administer the tests, we ensure it is as stress-free as possible. Pupils can take breaks if needed.

Which Subjects?

- **Reading Test**

  Paper 1 and Paper 2

(Writing is teacher assessed)

- **Mathematics Test**

  Arithmetic test and Reasoning test

Mathematics

Paper 1 – arithmetic

20 minutes, 25 marks

Paper 2 – reasoning

35 minutes, 35 marks

Mathematics

Arithmetic test

3 $10 + 20 =$ ☐

4 $18 - 8 =$ ☐

5 $88 - 4 =$ ☐

6 $3 \times 10 =$ ☐

21 $17 + 48 =$ ☐

1 mark

22 $\frac{1}{4}$ of $24 =$ ☐

1 mark

Mathematics

Reasoning test

10

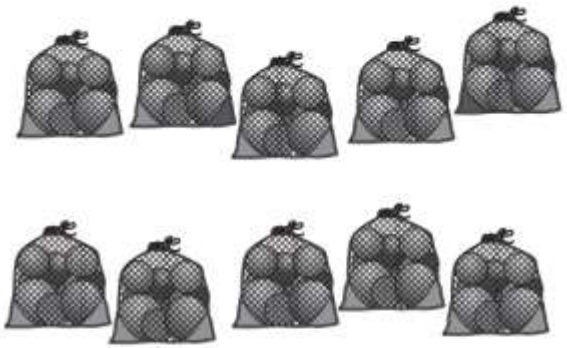

Sita puts **10** balls in each bag.

How many balls are in the bags **altogether**?

balls

1 mark

22 Use four **different** number cards to complete the number sentences below.

5 15 25 35 45 55

☐ + ☐ = 60

☐ + ☐ = 60

2 marks

18

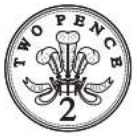

Ajay has **20p** in 2p coins.

How many 2p coins does Ajay have?

coins

1 mark

31 Write the missing number in the box.

13 + 6 = 10 + ☐

1 mark

Reading

Paper 1 – reading comprehension

30 minutes, 20 marks

Paper 2 – reading comprehension

40 minutes, 20 marks

Reading: Paper 1

But Bryn hadn't finished. He started to sort out his books and put all the ones about animals together and all the ones about trucks together. He wondered if Clare would like different kinds of books, as she was a girl, but he couldn't imagine anyone not liking animals and trucks. After all, his mother was always driving big tractors on the farm.

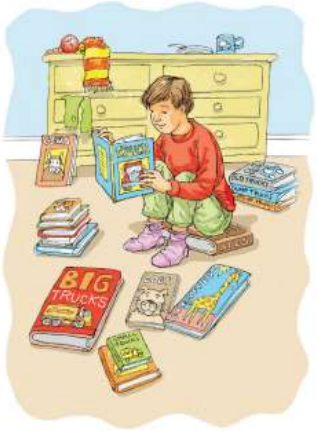

3 Which **two** topics did Bryn sort his books into?

1. _____

2. _____

1 mark

4 Who drives the tractor on the farm?

Tick **one**.

Bryn	☐	Bryn's dad	☐
Clare	☐	Bryn's mum	☐

1 mark

5 *...tried to peep around her legs...*

What does this tell you about Bryn?

Tick **one**.

He did not want to see his cousin.	☐
He was angry about the visit.	☐
He was nervous about meeting Clare.	☐
He did not like his cousin Clare.	☐

1 mark

6 Why was Bryn surprised when he met his cousin?

_____

1 mark

9 Think about the **whole story**.

Put ticks in the table to show which of these are **true** and which are **false**.

Sentence	True	False
Bryn liked to play with trucks.		
Bryn's mother worked on a farm.		
Bryn lived in a village.		

1 mark

Reading: Paper 2

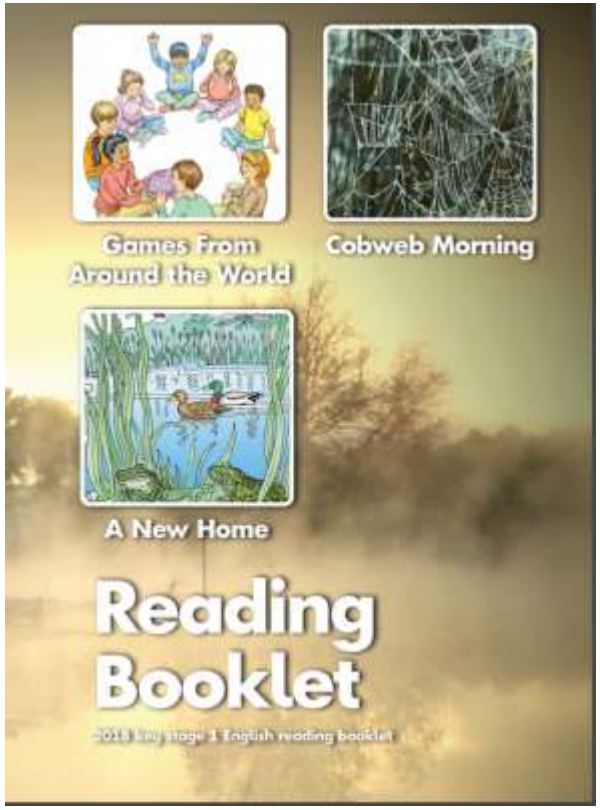

(pages 4–6)

6 Draw **four** lines to match these games to what the text says you need to win each one.

Oonch Neech	energy
Pilolo	speed
Statues	luck
Pass the Parcel	balance

1 mark

(page 9)

14 The ducks did not like the sea. Why not?

Write **two** reasons.

1. _____

_____

2. _____

_____

2 marks

Scaled Score

Mathematics	
Raw score	Scaled score
0	N
1	N
2	N
3	85
4	85
5	85
6	85
7	85
8	86
9	87
10	88
11	88
12	89
13	90
14	90
15	91
16	91
17	92
18	92
19	93
20	93

Mathematics	
Raw score	Scaled score
21	94
22	94
23	95
24	95
25	95
26	96
27	96
28	97
29	97
30	97
31	98
32	98
33	99
34	99
35	99
36	100
37	100
38	101
39	101
40	102

Mathematics	
Raw score	Scaled score
41	102
42	103
43	103
44	104
45	104
46	105
47	105
48	106
49	106
50	107
51	108
52	109
53	109
54	110
55	111
56	112
57	114
58	115
59	115
60	115

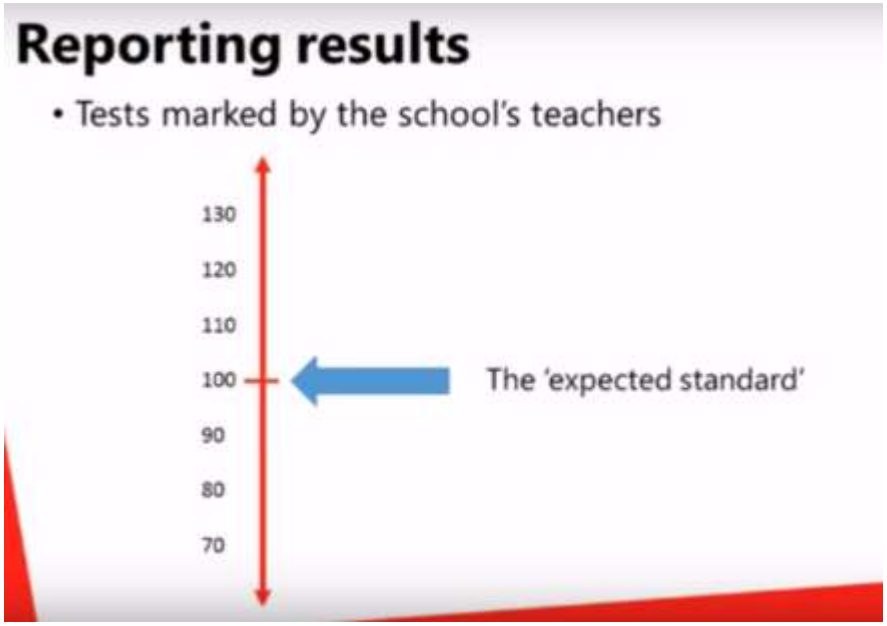

KS1 SATS 2022

Outcomes for English (reading & writing) and Maths:

Working Towards the expected standard
(below national expectations)

Working At the expected standard
(in line with national expectations: 'on-track')

Working at Greater depth within the expected standard
(above national expectations)

How to help your child

- **Continue to read books regularly**

(have discussions around what is happening, why characters behave as they do, how characters might be feeling and why)

- **Complete homework tasks**

- **Practise number facts**

(addition and subtraction number facts, as well as multiplication and division facts)

- **Ensure early nights and plenty of rest**

Questions

If you have any questions after today, please come and ask me or Ms Ghezzi…